SANT NIRANKARI PUBLIC SCHOOL

ASSIGNMENT I

SUB- ENGLISH

CLASS III

Name _____ Roll No. _____

1. Underline the adjectives in the sentences below.
   i. A mouse is a small animal.
   ii. I am unwell today.
   iii. My mother baked a delicious cake for me
   iv. Mount Everest is the highest mountain in the world.
   v. Cheetah is the fastest animal.

2. Fill in the blanks with appropriate pronouns.
   i. He hurt _____. (himself/ them)
   ii. I enjoyed _____ in the picnic. (themselves/ myself)
   iii. The teacher taught _____ a beautiful poem. (us/ he)
   iv. We _____ will divide the cake. (themselves/ourselves)
   v. The dog fell down _____. (himself/itself)

3. Fill in the blanks with appropriate verbs.
   i. I ____ enjoyed a lot yesterday. (has / had)
   ii. They _____ a lovely garden. (have/has)
   iii. He _____ taking part in a race. (were/was)
   iv. She ____ cooking food for guest. (am/is)
   v. The animals _____ moving freely in the jungle. (is/are)

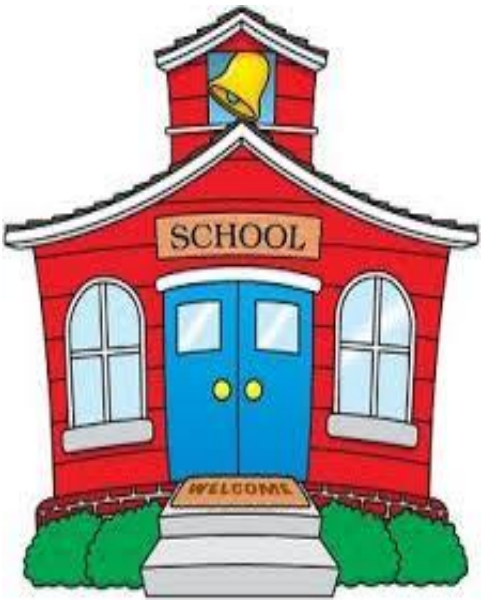

4. Look at the picture below and write down five lines.

_____

_____

_____

_____

_____

SANT NIRANKARI PUBLIC SCHOOL
TERM II ASSIGNMENT -I
CLASS – III SUBJECT - MATHEMATICS

Q-1) Fill in the blanks- [1 X 10 = 10 Marks]

i. 7528 m = _____km _____m.

ii. 6 m = _____cm.

iii. The standard unit of length is _____.

iv. 1 km = _____m.

v. 1 m = _____cm.

vi. Distance between Agra and Delhi is measured in _____.

vii. Height of a tower is measured in_____.

viii. Length of a classroom is measured in _____ .

Q-2) Solve :-

i.

	m	cm
+	43	43
	32	23
	_____	

ii)

	m	cm
−	67	55
	45	15
	_____	

iii.

	m	cm
+	43	43
	32	23
	_____	

iv)

	m	cm
−	67	55
	45	15
	_____	

Q3).Divide :-

i. 86 ÷ 5

Q-____
R-____

ii) 125 ÷ 6

Q-____
R-____

Q-4) Divide :-

i)1267 ÷ 10 Q- _____ R- _____
ii)459÷10 Q- _____ R- _____
iii)89÷10 Q- _____ R- _____

SANT NIRANKARI PUBLIC SCHOOL

TERM II ASSIGNMENT 1

SUB – SCIENCE

CLASS- III

1. Choose the correct alternative
   i. Part of the plant below the ground
      a. Leaf b. root c. flower d. none of these
   ii. Plants breathe through
      a. Nostril b. gills c. stomata d. none of these
   iii. Which of the following is an example of pleasant sound
      a. Singer singing b. car honking c. baby crying d. none of these
   iv. Book is an example of
      a. Luminous object b. non luminous object c. shadow d. none of these

2. Fill in the blanks with appropriate word.
   i. _____ becomes a fruit.
   ii. The part of the plant that connects the leaf to branch is _____.
   iii. Music is an example of _____ sound.
   iv. _____ is a push or pull on an object.

3. State whether the following statements are true or false.
   i. Dark patch of an object is called is called shadow. _____
   ii. Table is an luminous object. _____
   iii. Root system consists of leaf, fruit, flower. _____
   iv. The colour of the leaf is green because of presence of chlorophyll. __

4. Draw and label parts of a leaf.

SANT NIRANKARI PUBLIC SCHOOL
TERM II ASSIGNMENT1
CLASS-III SUBJECT –SOCIAL STUDIES

Q.1 Choose the correct alternative:-

1. What we get from milk?
   a.) Ghee c.) Curd
   b.) Butter d.) All of the above.
2. Kerala is rich in production of _____.
   a.)Mango c.)Spices
   b.) Orange d.) All of the above
3. Chennai is situated on the _____ coast of India.
   a.)West c.)East
   b.)South d.) North
4. Bharatnatyam is the famous classical dance of _____.
   a.)Maharashtra c.)Tamil Nadu
   b.)Gujrat d.)Andhra Pradesh
5. Lucknow is the capital of _____.
   a.)Karnataka c.) Uttar Pradesh
   b.)Bengaluru d.)Chandigarh
6. Bengaluru is famous for _____.
   a.)Rock garden c.)Silk sarees and Sandalwood items
   b.) Pink city d.)Rose garden
7. The city of Jaipur was planned by_____.
   a.)Maharaja Sawai Jai Singh c.)Hussain Ali
   b.)Akbar d.)Shah Jahan

Q.2 Fill in the Blanks:-

1) We all need food to _____ and get _____ for work.
2) People who do not eat meat ,fish and eggs are called_____.
3) Chennai has a _____ climate throughout the year.
4) Chennai is famous for its Industries like _____ ,_____ ,_____ and railway coach.
5) The major languages spoken in Hyderabad are _____ and _____.
6) Some important places of Hyderabad are the _____,Salar Jung Museum, Birla Mandir and _____ park.
7) Chennai has a _____ climate throughout the year.

Q.3 Name them:

1. Language spoken in Chennai._____
2. Important festival of Chennai._____
3. Same important places of Hyderabad._____
4. The major language spoken in Hyderabad ._____
5. Another name of Bengaluru._____