SANT NIRANKARI PUBLIC SCHOOL
WINTER HOLIDAY HOMEWORK(2018-19)
SUBJECT- ENGLISH
CLASS III

1. Read the passage below and answer the following questions.

Jeremy the squirrel

There is a squirrel that lives in my backyard. The squirrel is brown. He has black stripes on his tail. Sometimes I watch him gather nuts. Sometimes the squirrel climbs trees. I will name the squirrel Jeremy.

i. Where does the squirrel live?

_____.

ii. What is the colour of the squirrel?

_____.

iii. What does the squirrel gather?

_____.

2. Change the following nouns into more than one by adding-s,-es, -ies to them.

i. Tomato _____ vi. Church _____

ii. Leaf _____ vii. Key _____

iii. School _____ viii. Dish _____

iv. Thief _____ ix. Toy _____

v. Watch _____ x. class _____

3. Complete the sentences by using the correct adverbs.

i. I could not find my cat _____.

ii. The baby is crying _____.

iii. We should get up _____ in the morning.

iv. It is raining _____.

4. Fill in the blanks with correct prepositions.

i. I can see a boat _____ the picture.

ii. She is waiting ____ the bus stop.

iii. Do you dream _____ night?

iv. He was reading a book _____ the train.

5. Write an application the principal of your school asking for sick leave.

_____

_____

_____

_____

_____

_____

_____.

6. Make sentences with the following words.
   i. Playground
   ii. Everyday
   iii. Waiting
   iv. Loudly
7. In a A3 sheet make a table of "parts of speech" and give one example of each.

Note: Revise all the syllabus covered till December

SANT NIRANKARI PUBLIC SCHOOL
HOLIDAY HOMEWORK WINTER VACATION (2018-19)
SUBJECT – MATHS
CLASS- III

NAME-_____ ROLL NO. _____ DATE-_____

Q1. Shade the following:

a)

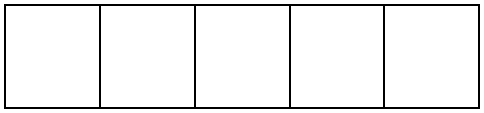

$\frac{3}{5}$

b)

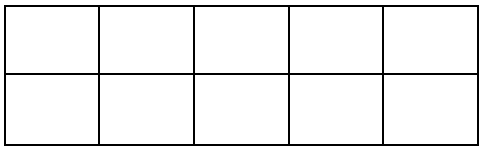

$\frac{5}{10}$

c)

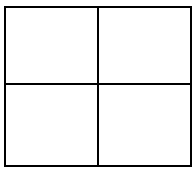

$\frac{1}{4}$

Q-2) ADD

	m	cm
	1 5 4	7 8
+	2 7	3 8

Q-3) SUBTRACT

	l	ml
—	5	4 6 5
	3	3 5 0

Q4. Write the fractions in words:

a) $\frac{4}{6}$

b) $\frac{1}{10}$

Q5. Compare.Write < , > or =.

a) $\frac{4}{6}$ ◯ $\frac{2}{6}$

b) $\frac{6}{7}$ ◯ $\frac{3}{7}$

c) $\frac{5}{9}$ ◯ $\frac{8}{9}$ d) 1 ◯ $\frac{6}{6}$

Q6.

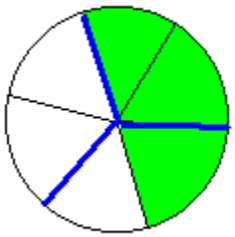

What fraction of the pie is shaded ?

Q7.

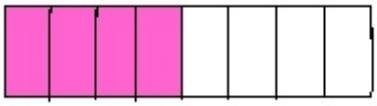

What fraction of the rectangle is shaded ?

Q8.

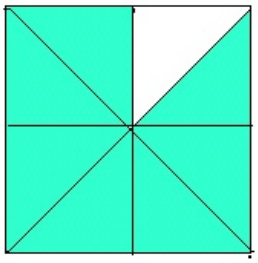

What fraction of the square is shaded?

Q9.

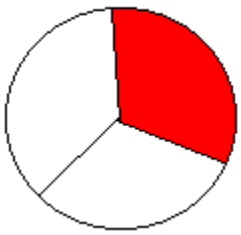

What fraction of the circle is shaded?

Q10. Fill in the blank using N for Numerator and D for Denominator.

a) In $\frac{2}{5}$, 5 is _____

b) In $\frac{6}{8}$, 6 is _____

Q11. Complete the table-

a. $\frac{1}{2} of\ 32$
b. $\frac{1}{5} of\ 45$

Q12.Arrange in ascending order-

i. 3/8, 5/6, 6/8, 2/4, 1/3

ii. 2/5, 7/5, 4/5, 1/5, 9/5

Q13. Arrange in descending order-

i. 2/7, 11/35, 9/14, 13/28

ii. 9/14, 11/14, 5/14, 13/14

Q14. Fill in the blanks-

i. One part out of the 4 equal parts is called _____

ii. $\frac{1}{2}$ can be read as _____

iii. One fourth of 20 = _____

iv. Fractions with numerator as 1 are called _____

v. Fractions with different denominators are called _____

vi. Fractions with same denominators are called _____

vii. $\frac{1}{5}$ is a/an _____ fraction.

Q15. Prepare a model of "CLOCK" using Roman Numbers.

SANT NIRANKARI PUBLIC SCHOOL
HOLIDAY HOMEWORK WINTER VACATION (2018-19)
CLASS: III
SUBJECT: SCIENCE

Q.1. Fill in the blanks with appropriate word:

(i) _____ is the underground part of a plant.

(ii) The smallest part of our body is called a _____.

(iii) A good house should get plenty of fresh air and _____.

(iv) Moving air is called _____.

(v) Music is a _____ sound.

Q.2. Write whether true or false:

(i) Plants breathe through stomata._____

(ii) The urinary bladder stores urine._____

(iii) Jute is a synthetic fibre. _____

(iv) Air contains dust particles. _____

(v) Natural fibres are obtained only from plants. _____

Q.3. Give one word answers:

(i) The part that becomes a fruit._____

(ii) The organ that pumps blood to all the body parts._____

(iii) Fibres that are made by human beings. _____

(iv) The change of weather after every few months._____

(v) A push or a pull applied on an object. _____

Q.4. Answer the following questions briefly:

(i) What are the two main parts of the plant?

(ii) Which organs make up the respiratory system?

(iii) What do clothes protect us from?

(iv) What are the different types of weather?

(v) What are the two features of solids?

Q.5.Define the following:

(i) Cell

(ii) Fibres

(iii) Leaf blade

(iv) Weather

(v) Melting

Q.6. Answer the following questions in detail:

(i) Why and when is it important to have a good posture?

(ii) Describe the different kinds of fibres with examples.

(iii) Draw a leaf and label its parts.

(iv) How does weather affect our daily life? Explain.

(v) How does water change its forms? Explain.

Q.7. Make models of the following:

(i) Water Cycle

(ii) Weighing balance

Q.8. Revise annual syllabus covered till December.

SANT NIRANKARI PUBLIC SCHOOL
HOLIDAY HOMEWORK
WINTER VACATION (2018-19)
SUBJECT – Social Studies
CLASS – III

Q1. Fill in the blanks

i) In Rajasthan men wear ____ with _____
ii) An important occupation of people living in the coastal area is _____
iii) Indian soil is good and fertile for_____
iv) _____ maintain law and order and protect us.
v) Each _____ has its own special type of dress

Q2. Write True and False for the following:

i) In winter we wear cotton clothes_____.
ii) Steamer is a means of land transport_____.
iii) Camel are used as a means of transport in the desert_____.
iv) Hyderabad is the Capital of Andhra Pradesh_____.
v) A watchman sleeps at night_____.

Q3. Match the following:

i)	Summer Season	a) Letter box
ii)	Punjabi	b) Beach
iii)	We drop letter in a	c) Cotton clothes
iv)	Pongal	d) Swami Vivekananda
v)	Marina	e) Salwar Kameez
vi)	Ramakrishna mission	f) Festival

Q4. Define the following terms:

i) Miniature
ii) Tributary
iii) Turnet
iv) Transport
v) Head quarters

Q5. Write short answer of the following:

i) When we celebrate Teacher's Day?
ii) What is transport?
iii) What is Flint?
iv) Where is Chennai situated?
v) Write any two land transport?

Q5. Draw diagram of:

i) Early man
ii) Wheel

Q6. Revise all the syllabus covered till December during your winter vacation.

संत निरंकारी पब्लिक विद्यालय

शीतकालीन अवकाश गृहकार्य (2018–19)

विषय : हिन्दी

कक्षा : तीसरी

नाम.....रोल नं0.....दिनांक :.....

प्र0 1. सही शब्द चुनकर खाली स्थान भरो

1. .....भालू नाच रहा है । (काला / पतला)
2. श्याम..... चाय पी रहा है । (गरम/ठंण्डी)
3. कोयल की आवाज़ .....है । (कर्कश/मधुर)
4. मुझे .....आम पसंद है । (रसीले/खट्टे)
5. सुरेश कपड़े सिलता है वह .....है (मोची/दरज़ी)

प्र0 2. रेखांकित शब्दो के लिंग बदलकर वाक्य दोबारा लिखिए

क. राजकुमार बगीचे में सैर कर रहा है ।

ख. अध्यापक कक्षा में पढ़ा रहे है ।

ग. धोबी कपड़े धो रहा है ।

घ. बकरी हरी घास खाती है ।

ड़. राजा बहुत दयालु था ।

प्र0 3. इन वाक्यों में सही विराम चिन्ह लगाओ

1. तुम कहाँ जा रहे हो
2. वाह कितना सुन्दर चित्र है
3. सीता गीता श्याम और राम खेल रहे है
4. रमा बाजार जा रही है
5. समीर बहुत खुश है

प्र0 4. रेखांकित शब्दों के वचन बदल कर वाक्य पूरे कीजिए

क. तितली उड़ रही है । ..... उड़ रही है ।

ख. चिड़ियाँ उड़ रही है । .....उड़ रही है ।

ग. उसकी बेटियाँ बहुत मेहनती है । उसकी .....बहुत मेहनती है ।

घ. डॉक्टर न रोगी को दवाइयाँ दी । डॉक्टर ने रोगी को .....दी ।

ड़. माँ ने हरी सब्जियाँ खरीदी । माँ ने हरी .....खरीदी ।

प्र0 5. निम्नलिखित शब्दों के सही विलोम शब्द पर गोला लगाओ

क.	धूप–	छाँव,	रोशनी,	अंधेरा
ख.	हँसना –	दुखी,	आनन्द	रोना

ग. सरदी – धूप गरमी पसीना

घ. बहुत – ज्यादा कम ऊपर

प्र0 6. सही उत्तर पर सही का चिन्ह लगाइए

क. राजा ने जोकर को क्या दिया ?

दण्ड ( ) चाँद ( ) इनाम ( )

ख. गंगा की धारा कसी है ?

मधुर ( ) निर्मल( ) श्याम ( )

ग. धरती में क्या सोता है ?

टयूबवेल ( ) जल भण्डार ( ) टिंकू ( )

घ. हम सब किसके अंश है

संसार के ( ) कुदरत के ( ) सूरज के ( )

प्र0 7. कोई भी एक कहानी चित्र बनाकर लिखिए ।

प्र0 8. कोई एक अनुच्छेद याद करो ।

प्रदूषण की समस्या / यदि मैं पक्षी होता

प्र0 9. कोई एक पत्र याद करो ।

जन्मदिन के लिये मित्र को नियंत्रण पत्र/दादी को गरमी की छुट्टियों में घर बुलाने के लिये पत्र ।

प्र0 11. प्रयोगात्मक कार्य

नयें साल का एक ग्रींटिग कार्ड बनाइए ।

प्र0 12. निम्नलिखित गद्यांश को पढ़कर पूछे गये प्रश्नों के उत्तर दीजिए

एक बार एक बाग में एक बंदर था उसे भूख लगी थी वह भोजन के लिये इधर–उधर धूम रहा था । तभी उसे एक घर में एक घड़ा भूने हुये चनों से भरा हुआ दिखाई दिया । बंदर ने अपने दोनो हाथ धडे में डाल दिये । अपनो मुट्ठी में उसने चने भर तो लिये पर अब उन्हें निकाल नहीं पा रहा था । हाथ निकालने की कोशिश करते–करते बहुत देर हो गई और घर का मालिक आ गया । अब बंदर फँस गया ।

1 बंदर को क्या लगी थी ।

उ0 .....

2 बंदर ने दोनो हाथ किसमें डाल दिये ?

उ0 .....

3 बहुत देर होने पर वहाँ कौन आ गया ?

उ0 .....

4 बंदर का लिंग बदलिए ।

उ0 .....